Lab: Simple Circuits AP Physics

Background
The flow of charges through a circuit is best illustrated by actually constructing such circuits, and analyzing them using concepts covered in class.

Objectives
To construct and analyze the behavior of four circuits: a simple switch circuit, a simple rheostat (variable resistance) circuit, a series circuit, and a parallel circuit.

Equipment
Leads, alligator clips, two 6.3-V light bulbs and sockets, an electric motor, two SPDT switches, 9-V battery and cap, multimeter.

Procedure

Part A. Simple Circuit

1. **Construct *both* of the following simple circuits**
   - Light with switch
   - Motor with switch and speed control, or light with switch and dimmer

You may have some idea of how to connect everything together, but you may want to consider drawing a circuit diagram *first*, and using that as guide in building your circuit. See the next page for an example of how to do that with a more complex circuit.

For both of these circuits, you'll need to:

a. Build the circuit and demonstrate to yourself that it works.

b. Draw a schematic diagram of the circuit using the appropriate symbols[1].

c. Use a multimeter to determine:
   i. the current flowing through each device in the circuit, and
   ii. the potential difference (voltage) over the battery and the light/motor

d. Identify on your schematic diagram
   i. the current flowing through each device in the circuit, and
   ii. the potential before and after each device in the circuit.

---

[1] Battery 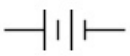 Resistor/Light bulb 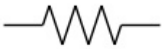 Switch 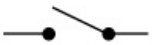

Capacitor 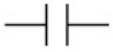 Voltmeter 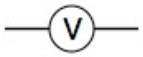 Ammeter 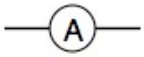

Lab: Simple Circuits AP Physics

Part B. Series and Parallel Circuits

1. Construct *both* of the following simple circuits

- Two lights in series (no switch necessary), connected to a battery.
- Two lights in parallel (no switch necessary), connected to a battery.

As mentioned previously, it might be a good idea to draw these circuits first, and then use the diagram to help you build the circuit. You can also use the diagram with symbols inserted to help identify which values you should record for *potential difference* (Volts) and *current* (Amps).

Basic parallel circuit.

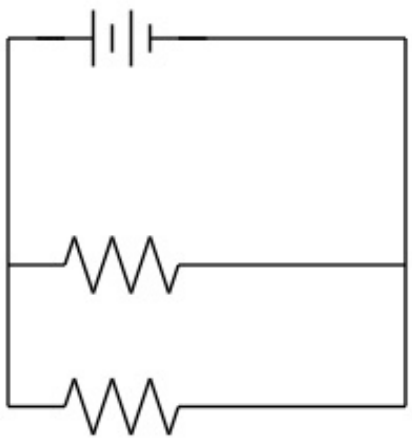

Parallel circuit with voltmeter and ammeter placements indicated.

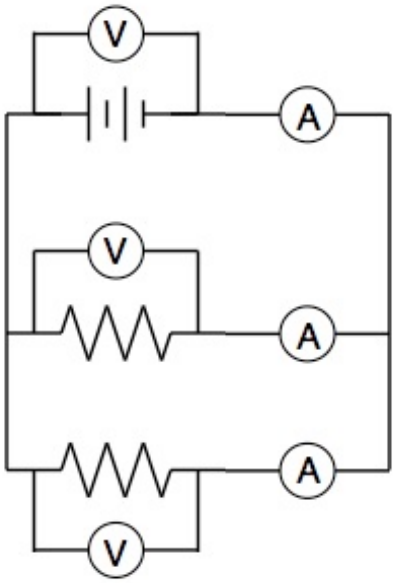

For both of these circuits, you'll need to:

a. Build the circuit and demonstrate (to someone, anyone!) that it works.

b. Draw a schematic diagram of the circuit using the appropriate symbols.

c. Use a multimeter to determine:
   i. the current flowing through each device in the circuit, and

   ii. the potential difference (voltage) over the battery and the light/motor

d. Identify on your schematic diagram
   i. the current flowing through each device in the circuit, and

   ii. the potential before and after each device in the circuit.

e. Identify what happens in each circuit when you unscrew one of the light bulbs.

Questions

Part A. Simple Circuit

1. What was the relationship between the potential difference measured over the battery and the potential difference over the light or motor? Which of these devices produced an increase in potential in the circuit, and which of these devices caused a decrease in the potential in the circuit?

Part B. Series and Parallel Circuits

1. What was the relationship between the potential difference measured over the battery, and the potential differences over the two lights in each circuit?
2. What was the relationship between the current running through the battery and through the two lights in each circuit?
3. What happened when you unscrewed one of the light bulbs in each circuit? What did the behavior of the light bulbs reveal about the flow of current through the circuit?

Notes on Using a Multimeter

Part A. Measuring Change in Potential / Voltage

To measure a change in potential over / across a device (resistor, battery, light bulb, motor, capacitor, etc.):

1. Place the red (positive) lead in the + jack.
2. Place the black (negative, common, ground) lead in the - jack.
3. Turn the multimeter on (if it has a power switch).
4. Set the multimeter initially to its appropriate Voltage setting. If you're not sure what the potential is that you might be measuring, use a higher setting, and adjust it downwards as necessary once the circuit is operating.
5.

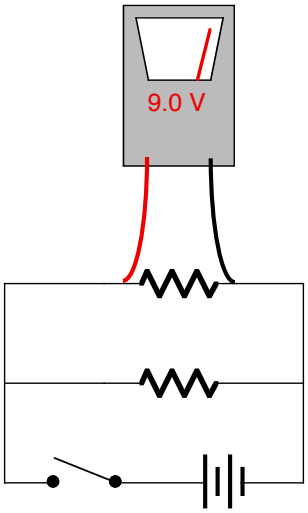

Place the red lead from the Voltmeter at the high potential end of the device, and the black lead from the Voltmeter on the other side of the device, at the low potential end. (See diagram.)
6. Read the potential difference across the device on the meter.

Part B. Measuring Current through a circuit

NOTE: It is *extremely* easy to destroy a meter when trying to measure current! Follow these instructions carefully, and have the instructor check your setup before you apply power!

To measure current flow *through* a circuit:

1. Place the red (positive) lead in the + jack.
2. Place the black (negative, common, ground) lead in the - jack.
3. Turn the multimeter on (if it has a power switch).
4. Set the multimeter initially to its appropriate Current setting. If you're not sure what the current is that you might be measuring, use the highest setting, and adjust it downwards as necessary once the circuit is operating.
5.

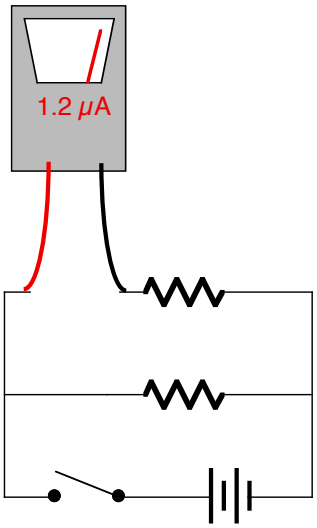

Disconnect the circuit where you want to measure current. Then place the red lead from the Ammeter at the high potential wire, and the black lead from the Ammeter at the low potential wire. The ammeter acts to complete the circuit. (See diagram.)
6. Read the current through this part of the circuit on the meter.

Additional Notes